Add the money in each box:

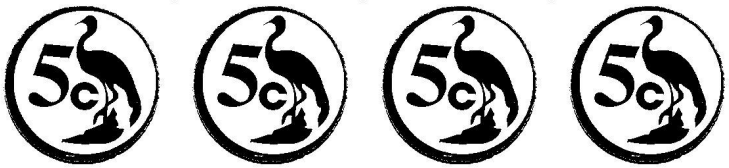	cents
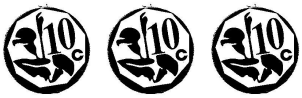	cents
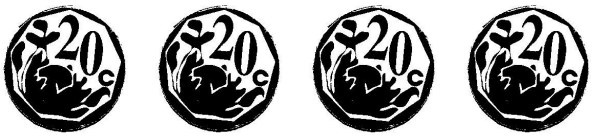	cents
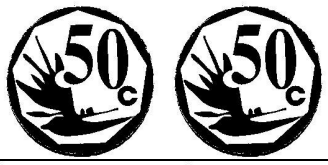	cents
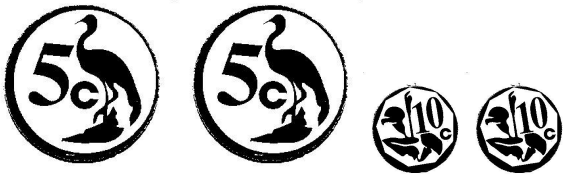	cents
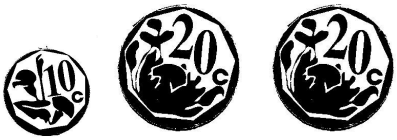	cents
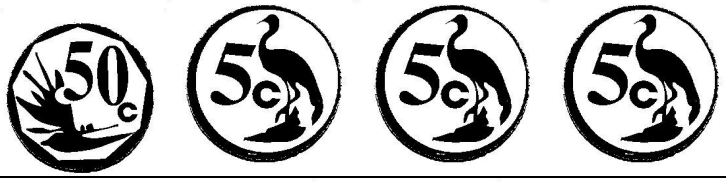	cents
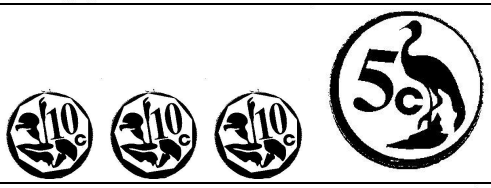	cents
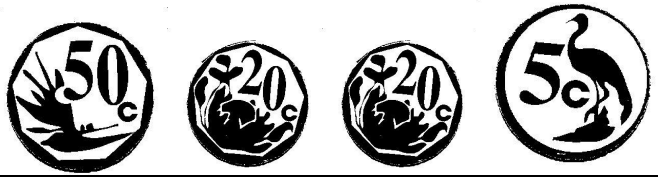	cents

Copyright © By Nadene Esterhuizen
www.south-african-homeschool-curriculum.com

Match the money to the correct amount

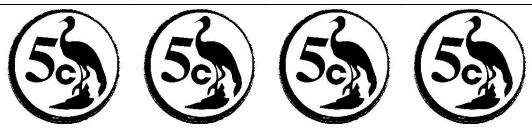	15 cents
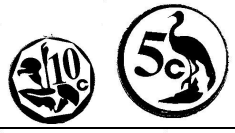	20 cents
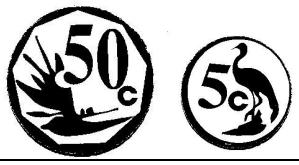	25 cents
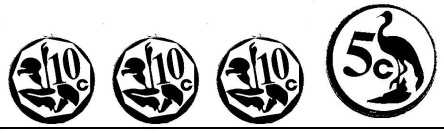	55 cents
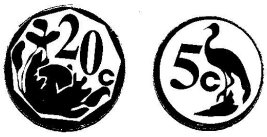	35 cents
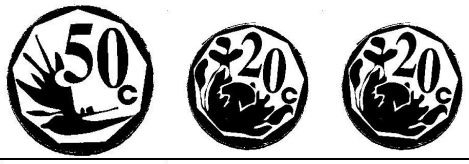	70 cents
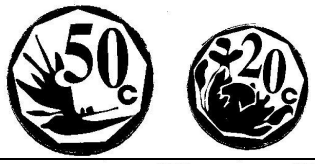	40 cents
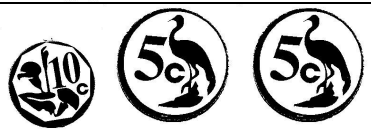	90 cents
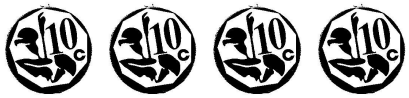	20 cents
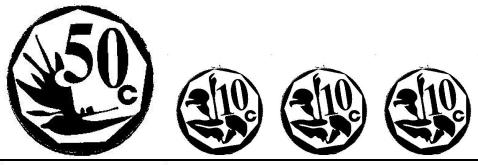	60 cents
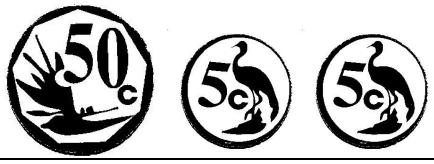	80 cents

Copyright © By Nadene Esterhuizen
www.south-african-homeschool-curriculum.com

Practice with rand coins:

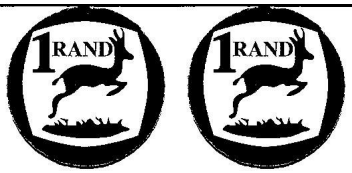	_____ Rands R_____
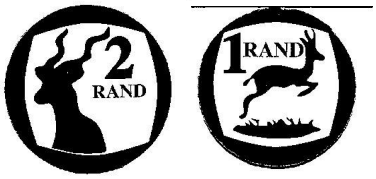	_____ Rands R_____
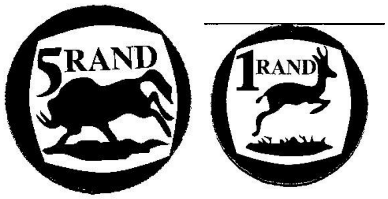	_____ Rands R_____
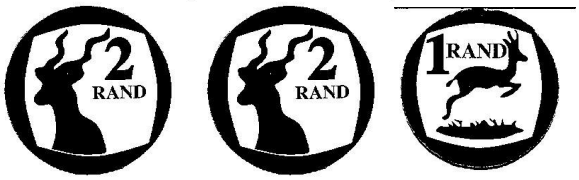	_____ Rands R_____
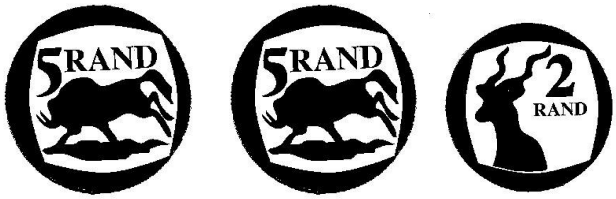	_____ Rands R_____
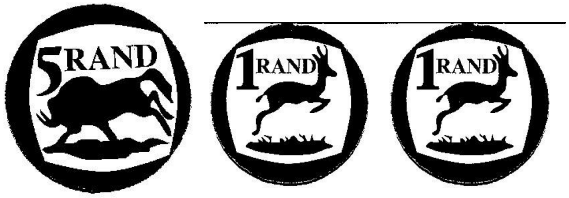	_____ Rands R_____
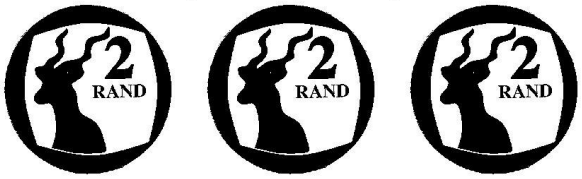	_____ Rands R_____

Copyright © By Nadene Esterhuizen
www.south-african-homeschool-curriculum.com

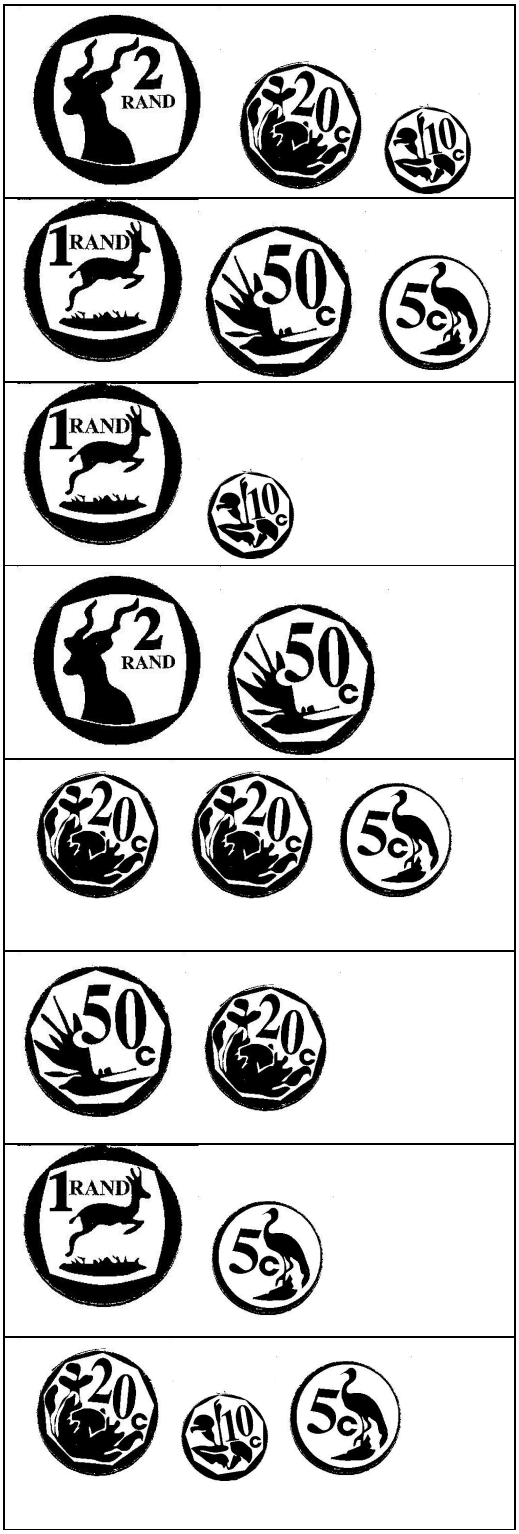

Find the correct coins to make the following rands and cents to buy what is on the sales ticket:

○	R1,10 ball of wool
○	R1, 05 book
○	R2,30 toy car
○	45c a toffee
○	35c beads
○	R1,55 2 pens
○	R2,50 bucket
○	R1,10 chocolate

Copyright © By Nadene Esterhuizen
www.south-african-homeschool-curriculum.com

Circle or colour in the correct coins

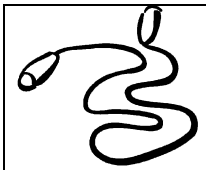 R2,50	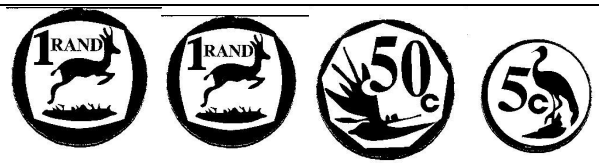
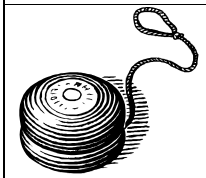 75c	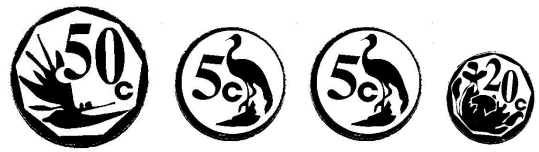
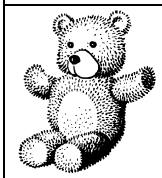 R5,50	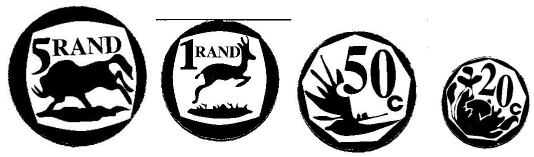
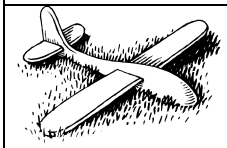 R7,00	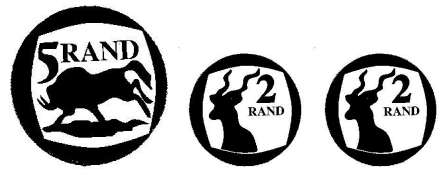
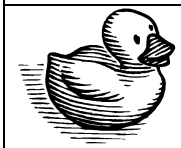 25c	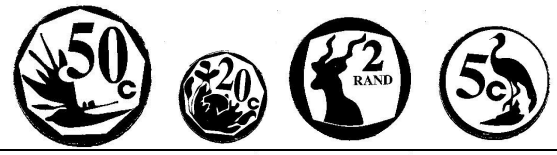
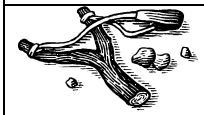 R1,55	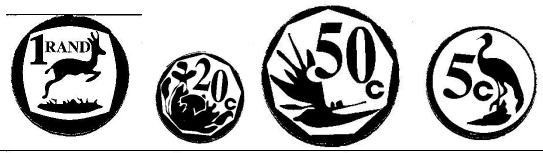
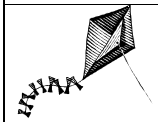 R4,60	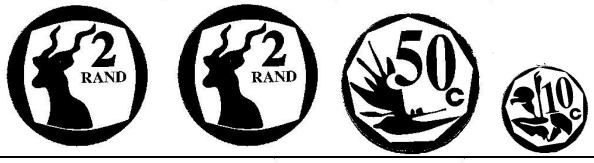
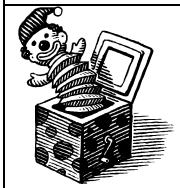 R6,80	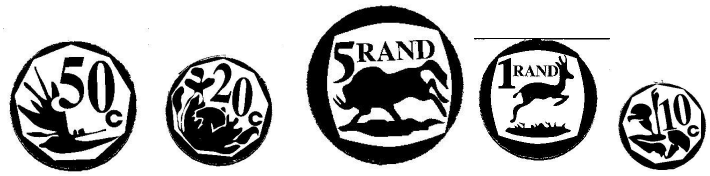

Copyright © By Nadene Esterhuizen
www.south-african-homeschool-curriculum.com

More or Less money. Write the amount in each box. Cut out and group the shapes from each row - most or less

R__,___

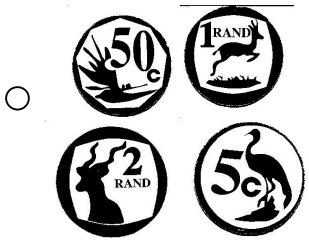

R__,___

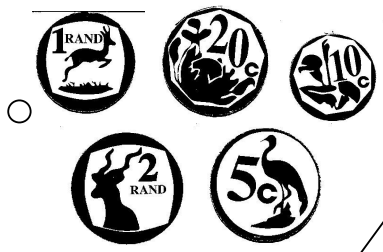

R__,___

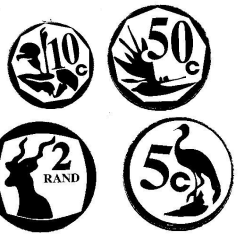

R__,___

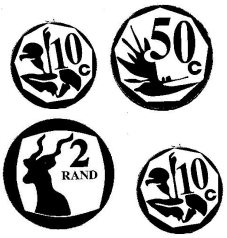

R__,___

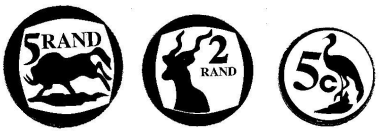

R__,___

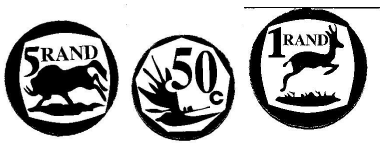

R__,___

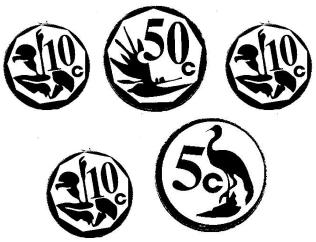

R__,___

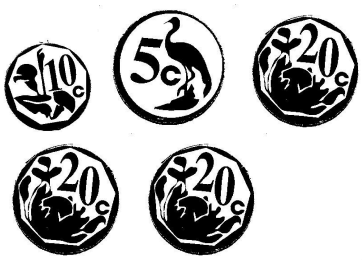

Copyright © By Nadene Esterhuizen
www.south-african-homeschool-curriculum.com

Write Yes or No
Is the amount of money is enough to buy the item?

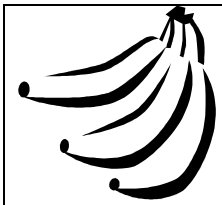 75c 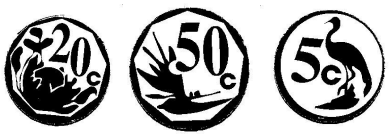	
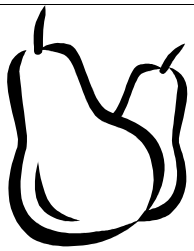 45c 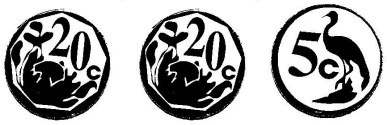	
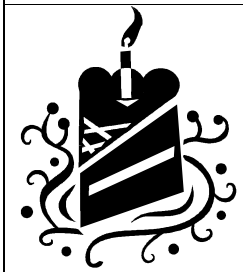 R2,50 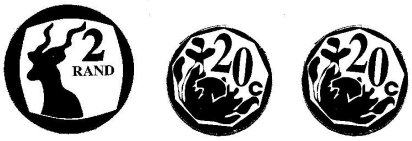	
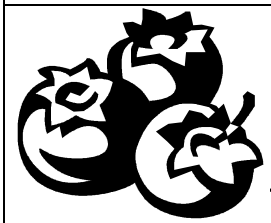 75c 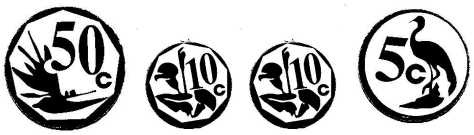	
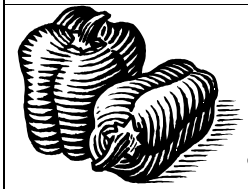 90c 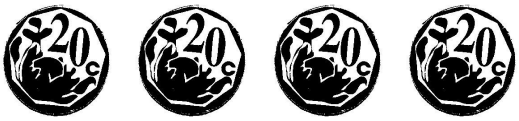	
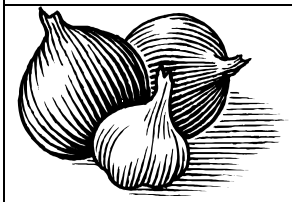 35c 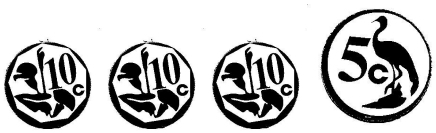	
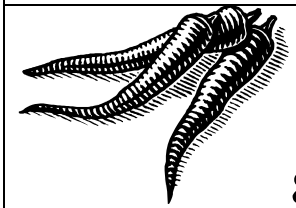 85c 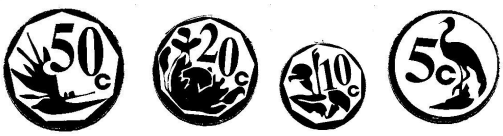	

Copyright © By Nadene Esterhuizen
www.south-african-homeschool-curriculum.com

How much money is there in each set?

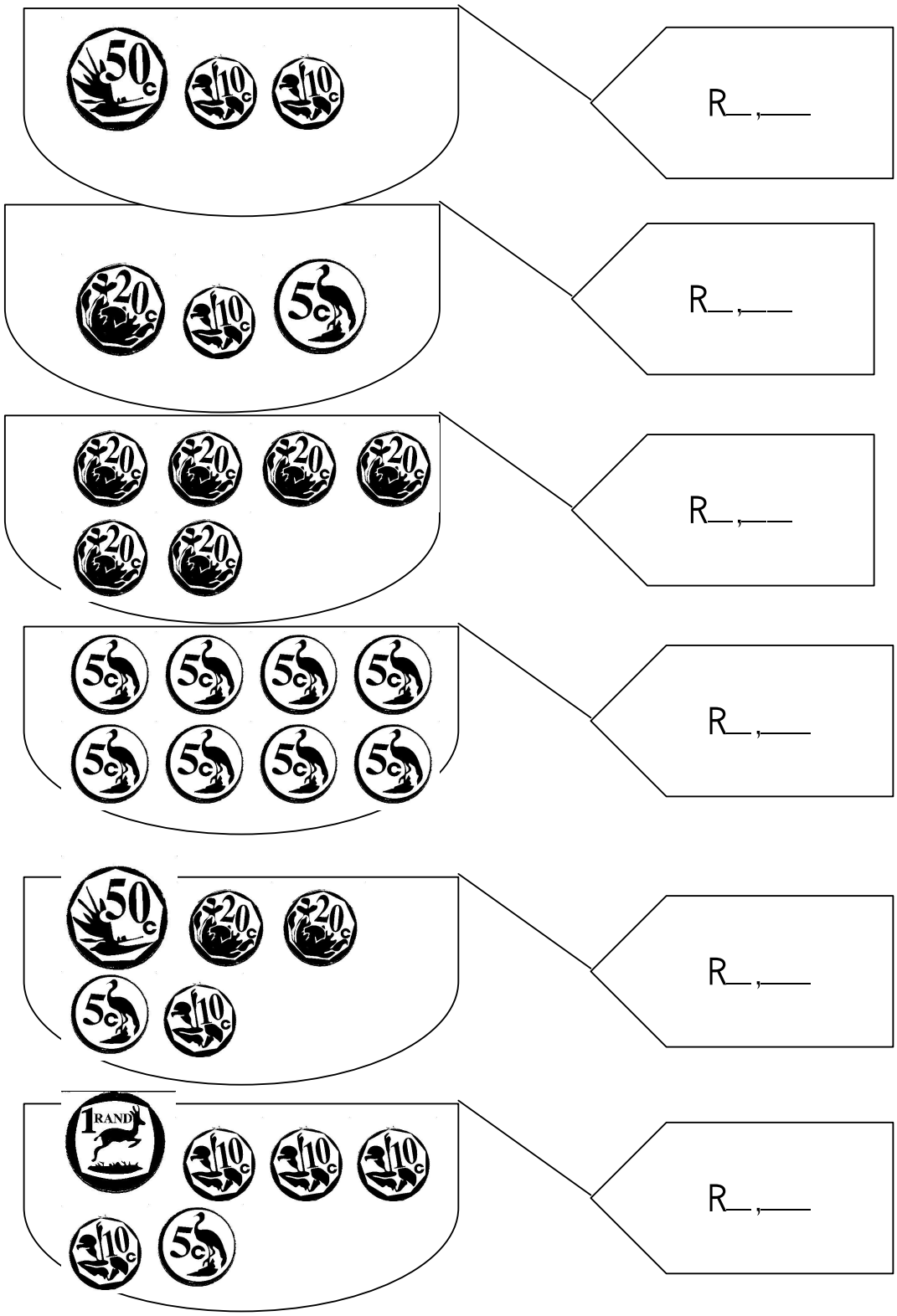

Copyright © By Nadene Esterhuizen
www.south-african-homeschool-curriculum.com

Changing money – join to the right coin

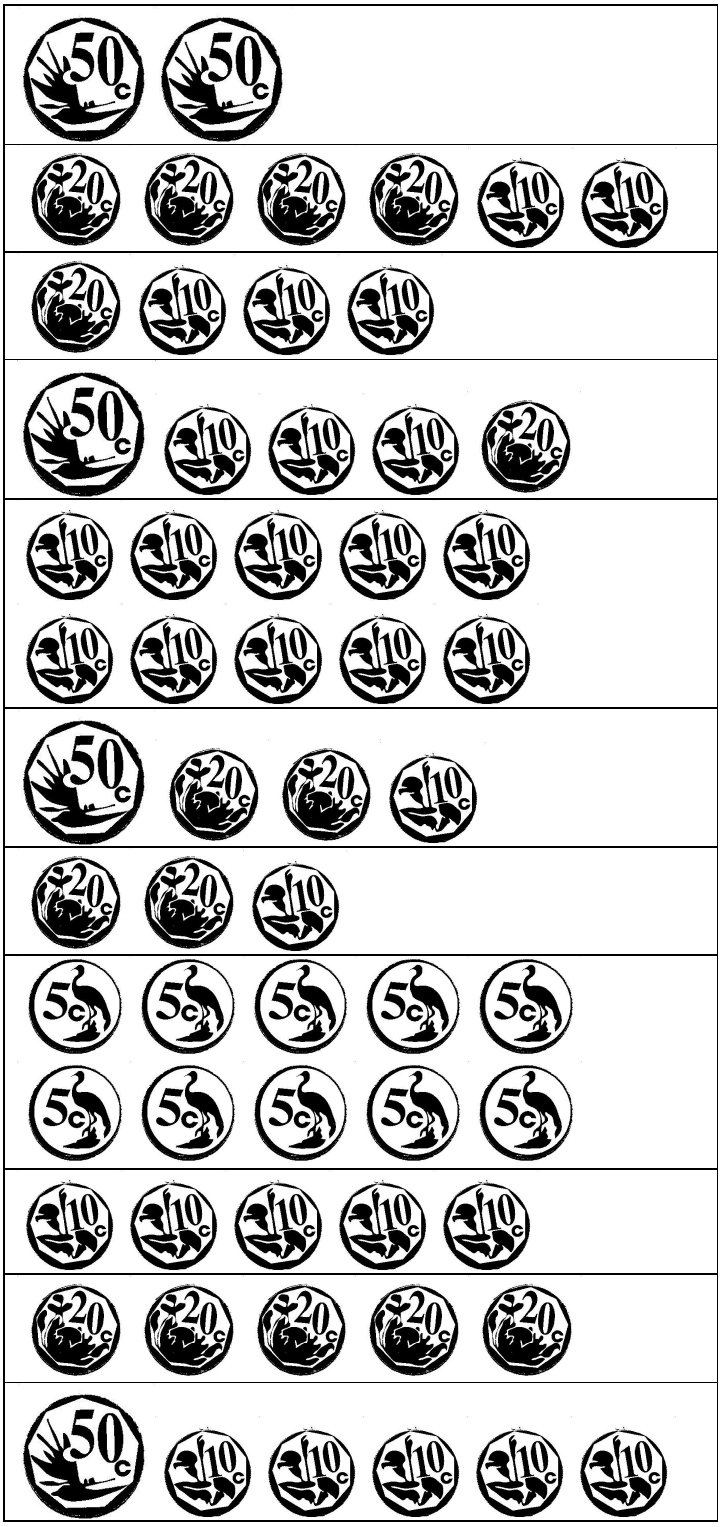

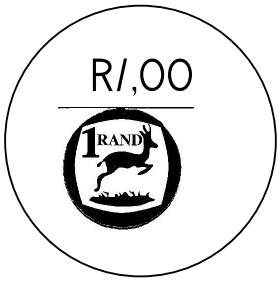

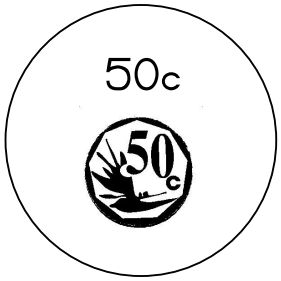

Copyright © By Nadene Esterhuizen
www.south-african-homeschool-curriculum.com

Which is cheaper?

R4,00	R0,55
R5,50	R5,05
R0,75	R0.90
R2,00	R0,25
R3,30	R3,80
R12	R11,95
R1,90	R1,95

Copyright © By Nadene Esterhuizen
www.south-african-homeschool-curriculum.com

Shopping

How much money do you need to buy these 2 things?

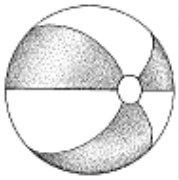 R4,00 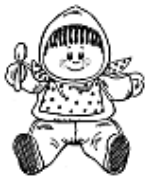 R1,90		R__,___
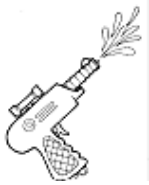 R3,80 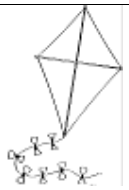 R3,00		R__,___
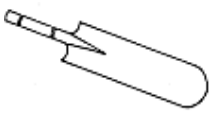 R5,50 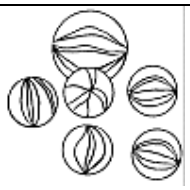 50c		R__,___
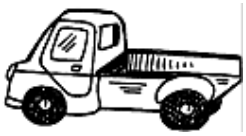 R10 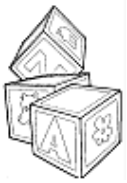 75c		R__,___

How much change do you get from R5 if you buy this?

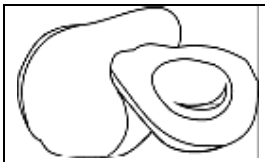 R2,50	
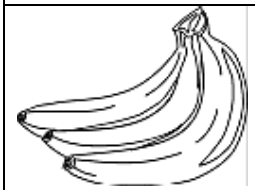 R3,00	
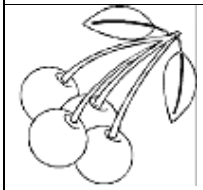 R4,20	
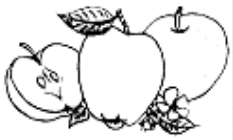 R1,30	

Copyright © By Nadene Esterhuizen
www.south-african-homeschool-curriculum.com

Work out the money you have, will spend and the change you will receive

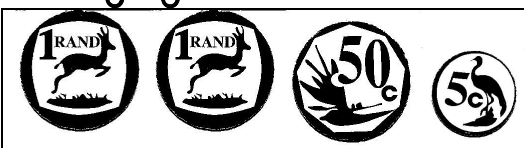 R_ ._ _	You spend R/,50	Your change is R_,_ _
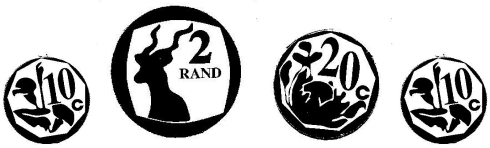 R_ ._ _	You spend R2,00	Your change is R_,_ _
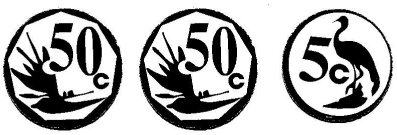 R_ ._ _	You spend 50c	Your change is R_,_ _
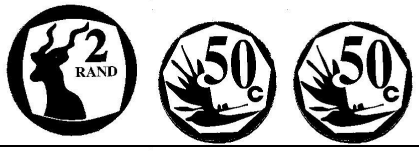	You spend R2,00	Your change is R_,_ _
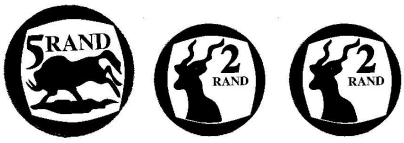	You spend R5,00	Your change is R_,_ _
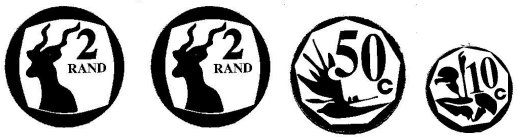	You spend R2,/0	Your change is R_,_ _
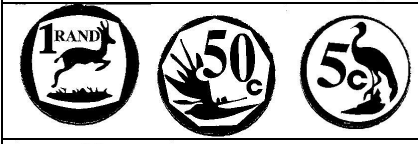	You spend 55c	Your change is R_,_ _
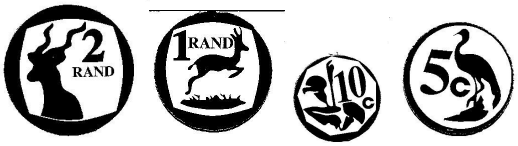	You spend R2,/0	Your change is R_,_ _
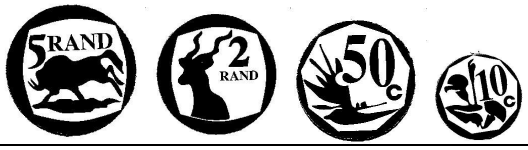	You spend R6,00	Your change is R_,_ _

Copyright © By Nadene Esterhuizen
www.south-african-homeschool-curriculum.com

South African Money

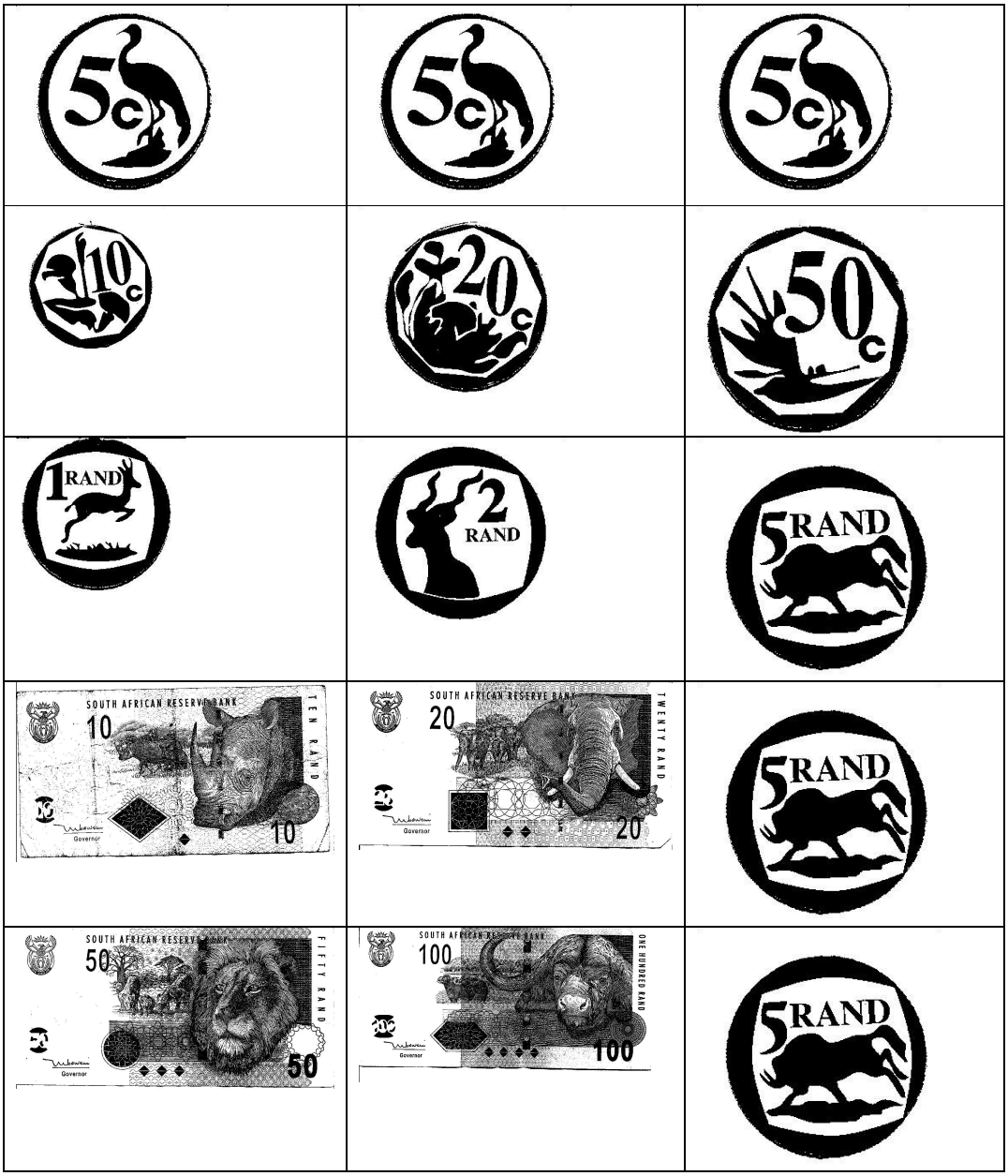

Use these to create your own money activities.

Copyright © By Nadene Esterhuizen
www.south-african-homeschool-curriculum.com